Name _____ Date _____

Parallel, Perpendicular or Intersecting Lines

Classify whether pairs of lines are parallel, perpendicular and intersecting.

1.

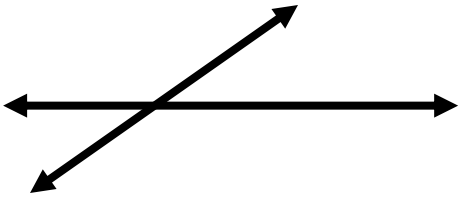

_____

2.

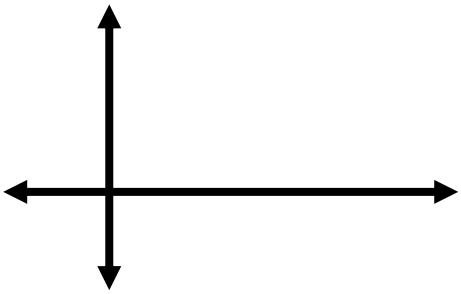

_____

3.

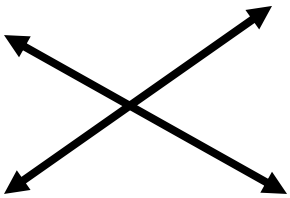

_____

4.

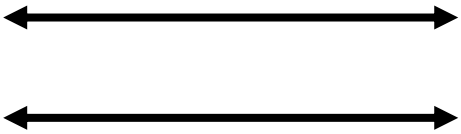

_____

5.

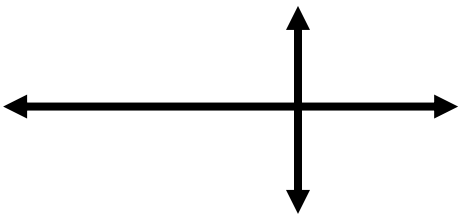

_____

6.

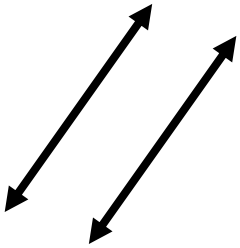

_____

7.

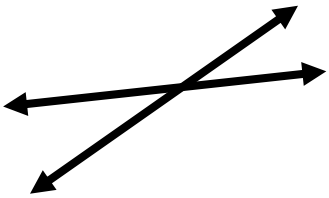

_____

8.

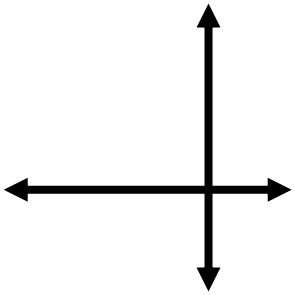

_____

© This geometry worksheet is from www.teach-nology.com